How Many Are There?

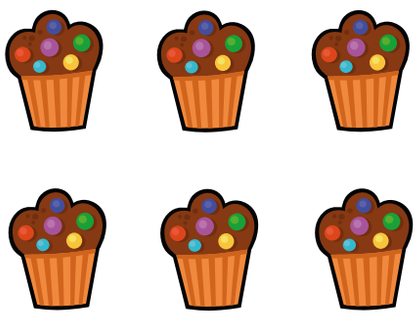

Name:

Surname:

6
7
4
5

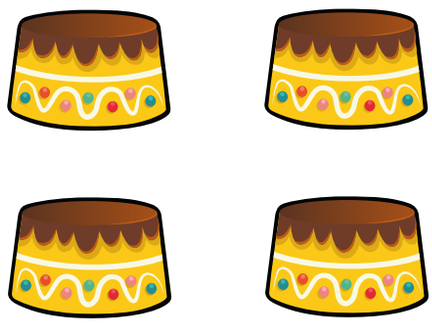

5
7
4
6

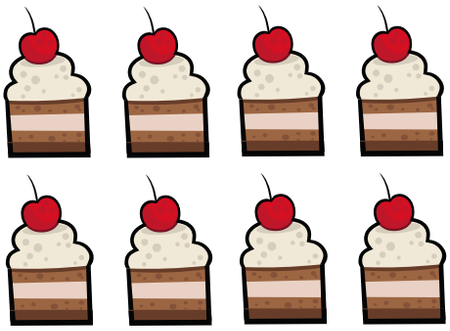

9
8
7
6

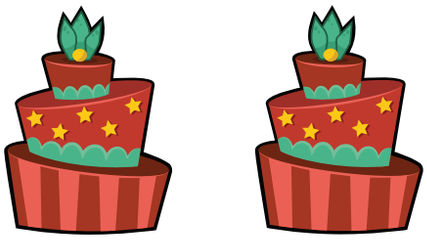

4
5
3
2

How Many Are There?

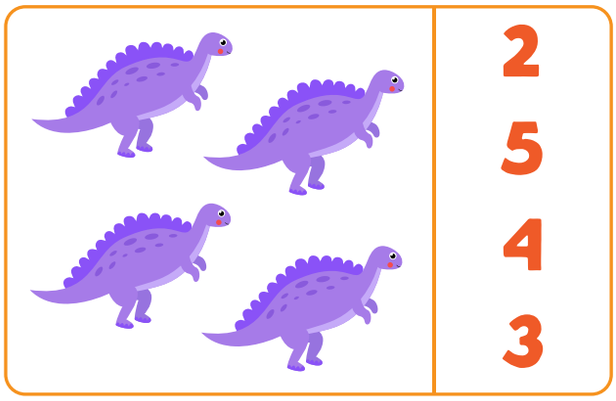

Name:

Surname:

2
5
4
3

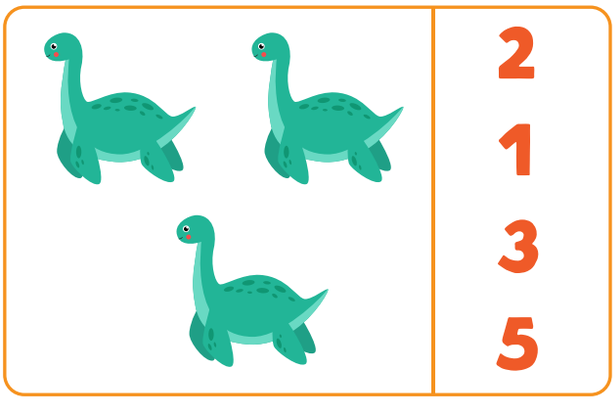

2
1
3
5

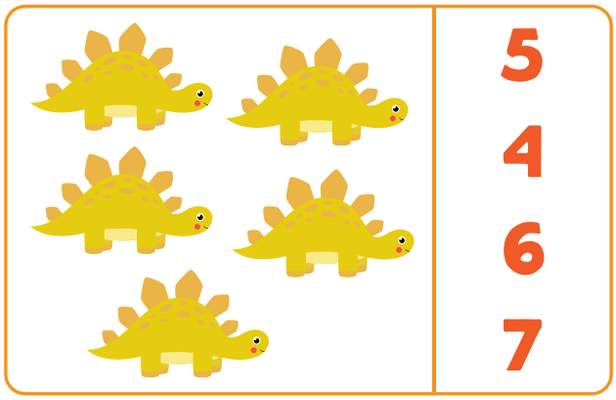

5
4
6
7

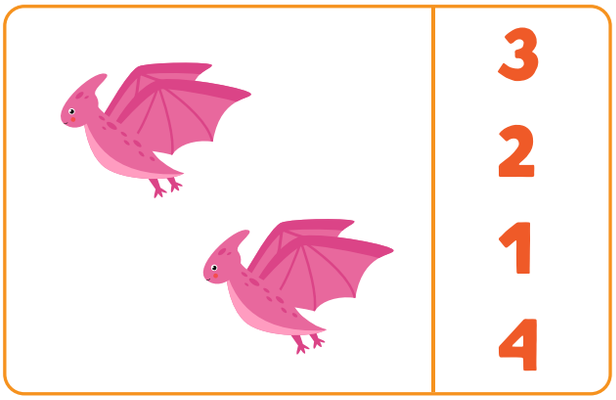

3
2
1
4

How Many Are There?

Name:

Surname:

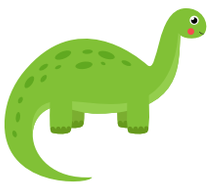

3
2
4
1

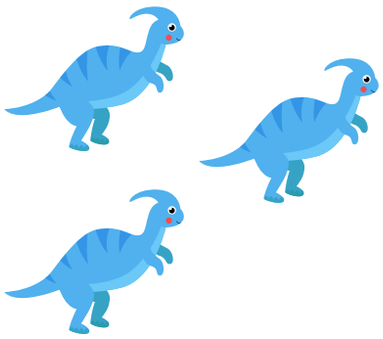

5
2
3
4

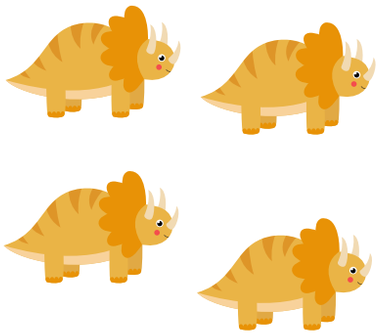

1
3
4
2

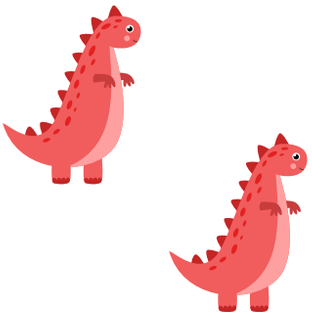

3
4
1
2

How Many Are There?

Name:

Surname:

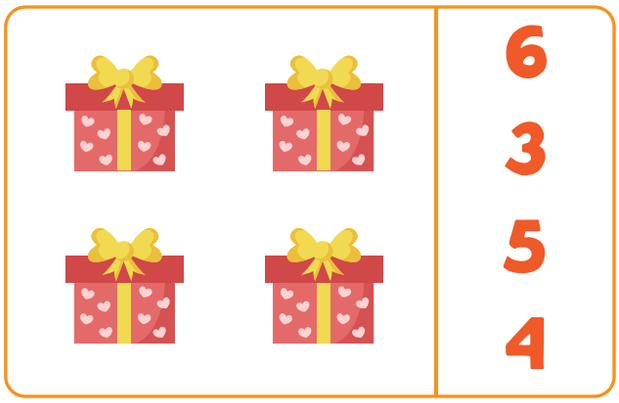

6
3
5
4

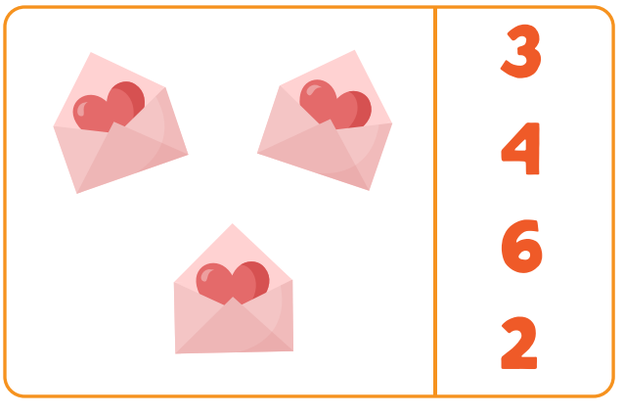

3
4
6
2

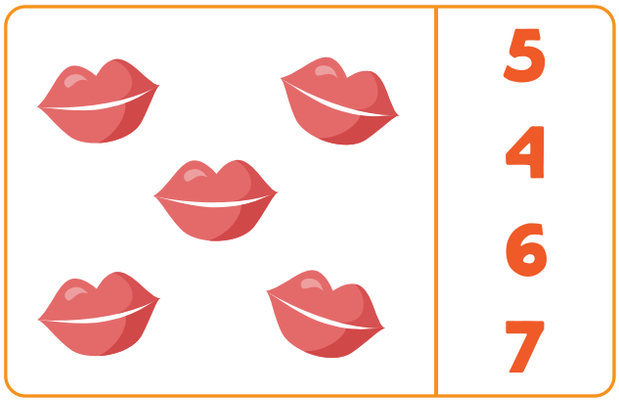

5
4
6
7

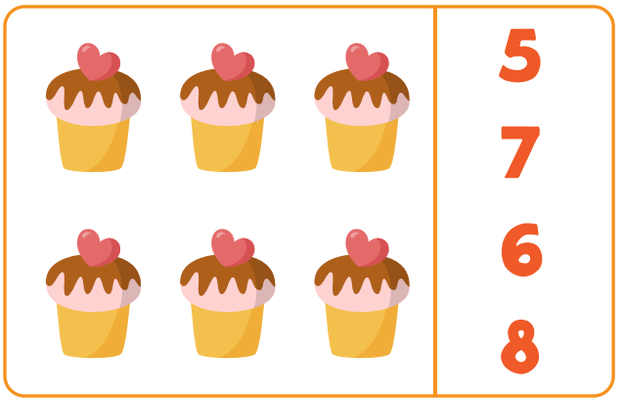

5
7
6
8

How Many Are There?

Name:

Surname:

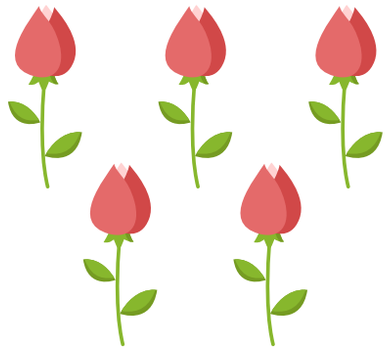

8
7
6
5

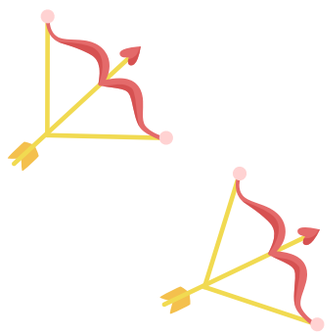

2
1
0
3

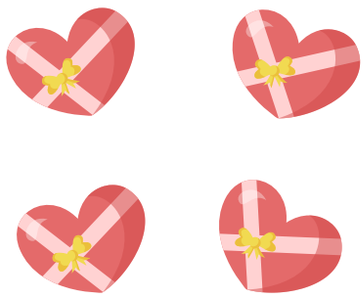

5
1
3
4

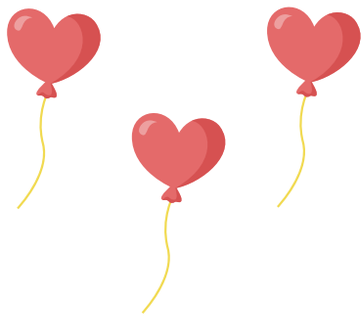

1
4
3
5

How Many Are There?

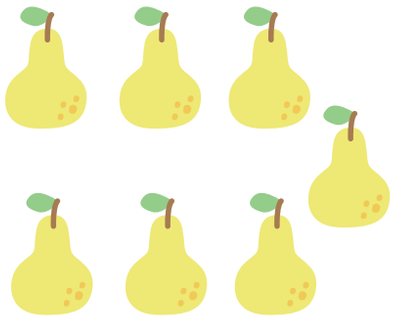

Name:

Surname:

6
7
8
9

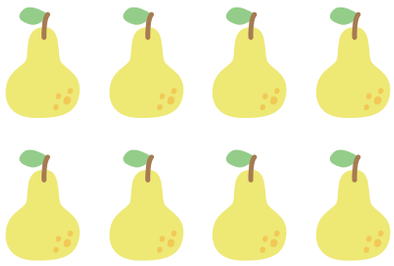

7
8
9
6

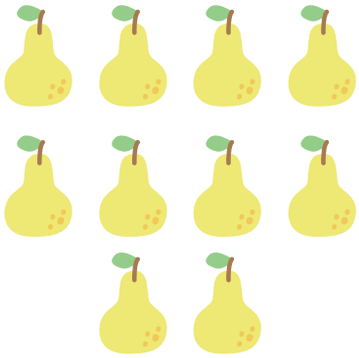

9
10
8
7

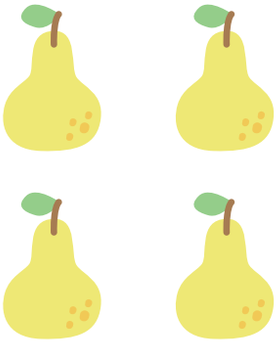

7
3
6
4

How Many Are There?

Name:

Surname:

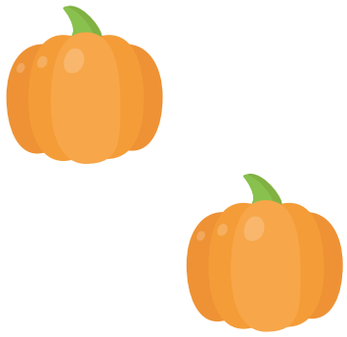

1
2
4
3

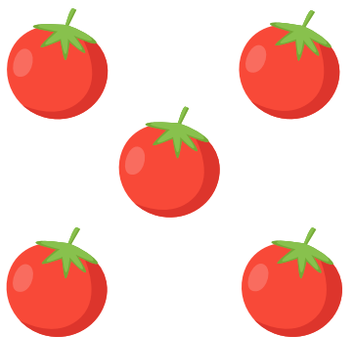

5
4
7
3

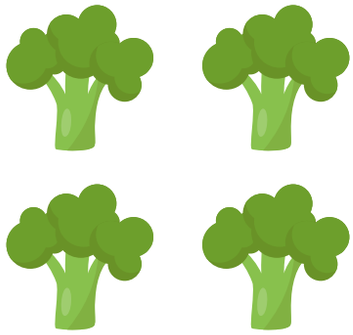

2
3
4
5

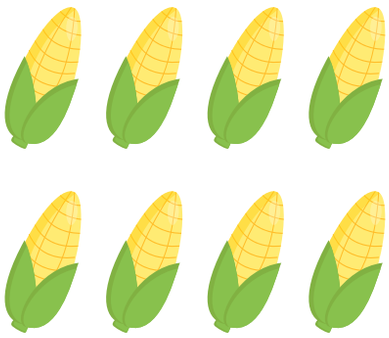

7
6
9
8

How Many Are There?

Name:

Surname:

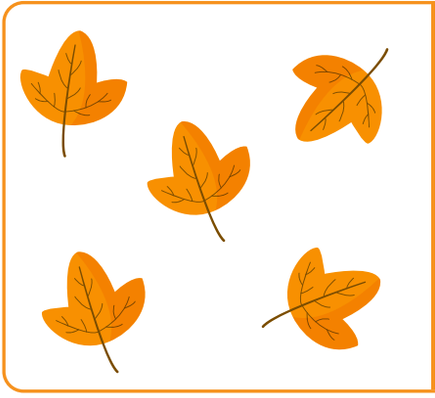

5
3
4
6

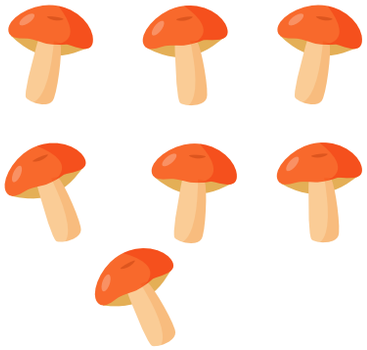

8
7
9
6

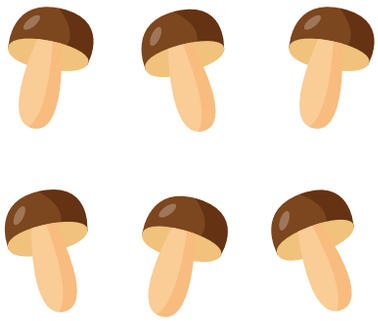

4
5
7
6

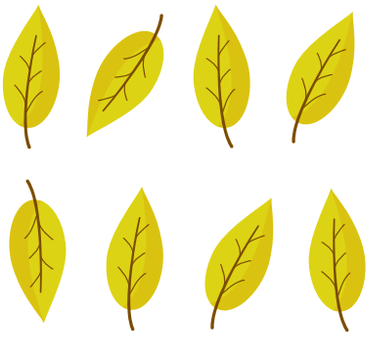

9
8
7
6

How Many Are There?

Name:

Surname:

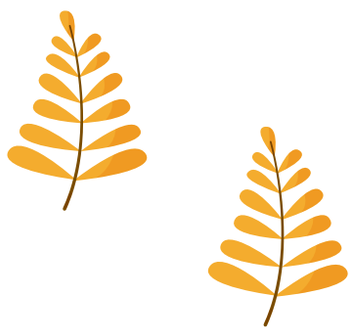

3
5
4
2

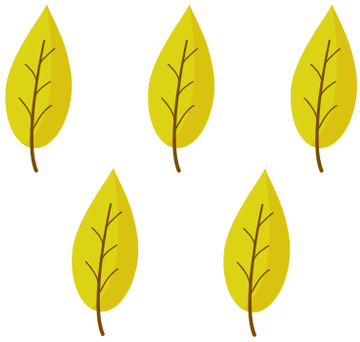

5
4
6
3

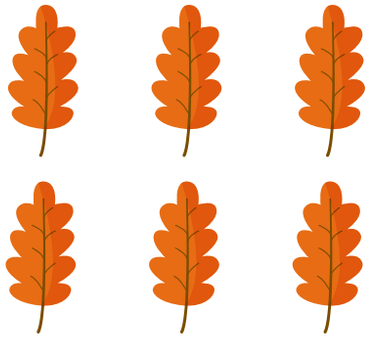

5
7
6
4

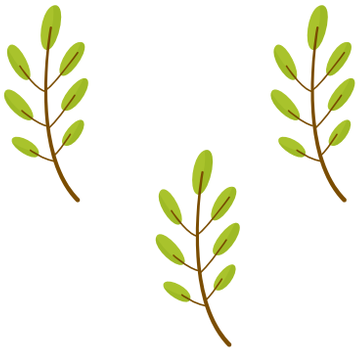

3
4
5
6

How Many Are There?

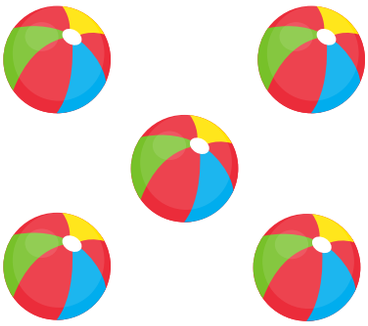

Name:

Surname:

5
3
4
2

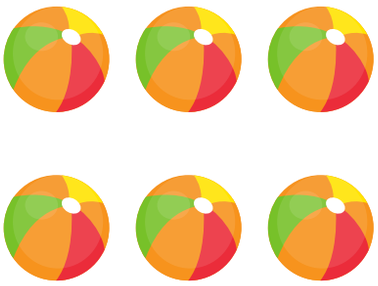

4
6
7
5

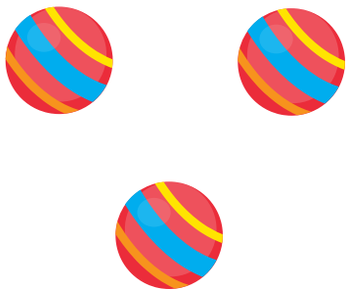

1
3
4
2

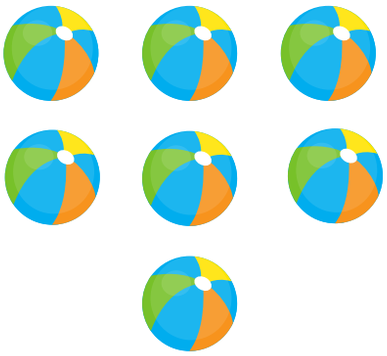

5
6
8
7